Name: _____ Date: _____

Angles – Vertex Inside & Outside

vertex is on the **CENTER** of the circle		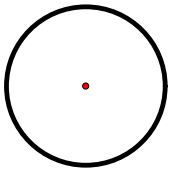
vertex is on the **EDGE** of the circle		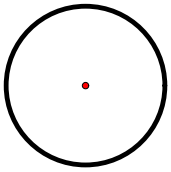
vertex is **INSIDE** of the circle		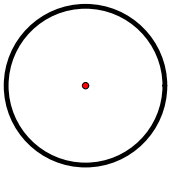

Solve for x:

1.

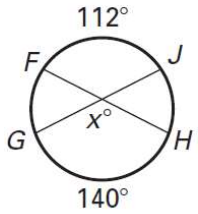

2.

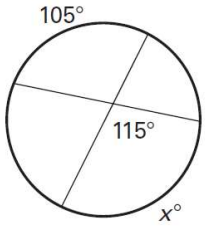

3.

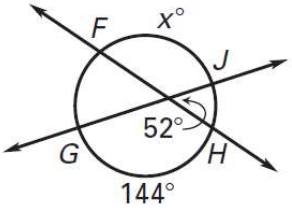

vertex is **OUTSIDE** of the circle		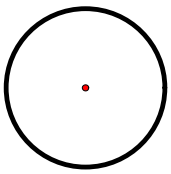

Solve for the variable:

4.

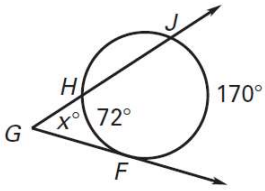

5.

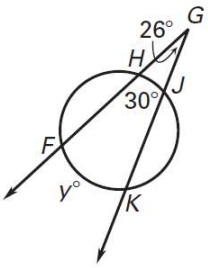

6.

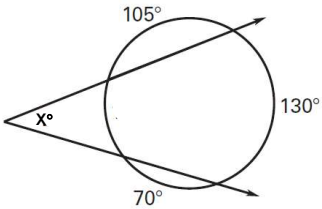